Science Virtual Learning

7th Grade Science Characteristics of High and Low Pressure

April 10, 2020

7th Grade/Science
Lesson: April 10, 2020

Objective/Learning Target:
I can identify weather connected with high and low air pressure systems.

Warm up Part 1

Making Observations: on a sheet of paper, write down the observations that you make about today's weather. Include:

1) Are there any clouds? If so, are there just a few? Is the sky covered with clouds? Can you see the sun?

2) Temperature: Is it warm? Is it cold?

3) Wind? Is there any wind? Is there a little? Is there a lot of wind?

Warm-up Part 1 (continued)

5) How does today’s weather compare to yesterday’s weather? Is it the same? Did it change? If it changed, how did it change?

Video: Pressure Systems

Watch this short video on High and Low pressure systems affect the weather…

How does atmospheric pressure affect weather?

Warm-up Part 2: Vocabulary

Write the following terms down on your paper along with the pictures (as best you can!)

1) Altitude
2) High-pressure
3) Low-pressure
4) Cold front
5) Warm front

Vocabulary - Altitude

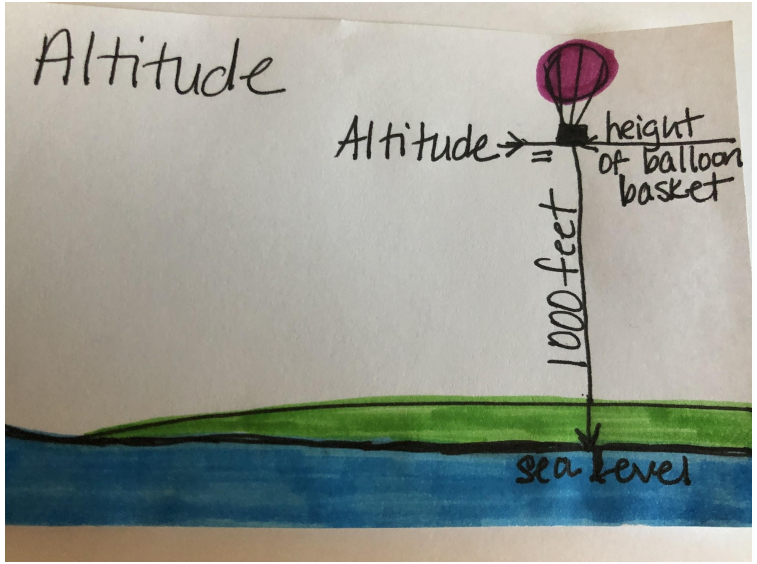

Altitude - the distance above sea level.
“The altitude of the balloon’s basket was 1000 feet.”

Vocabulary - High pressure

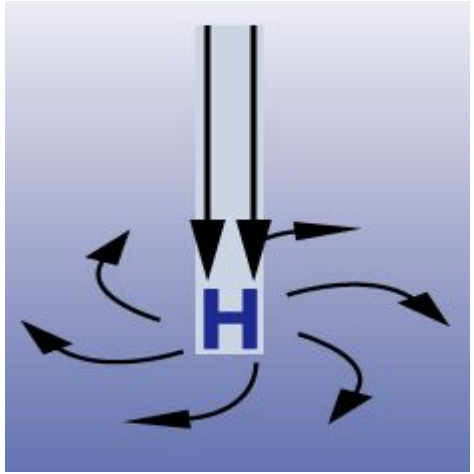

High pressure - usually a calm and clear weather system that happens when air sinks down in a high-pressure center and moves outwards towards areas of low-pressure near Earth’s surface.
Motion: Clockwise in rotation

Vocabulary - Low-Pressure

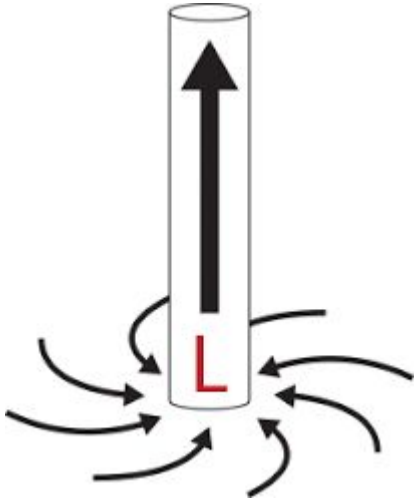

Usually a large and stormy weather system that occurs when air moves around and into a low-pressure center, moving upwards in altitude. Motion is counter-clockwise in rotation

Vocabulary- Cold front

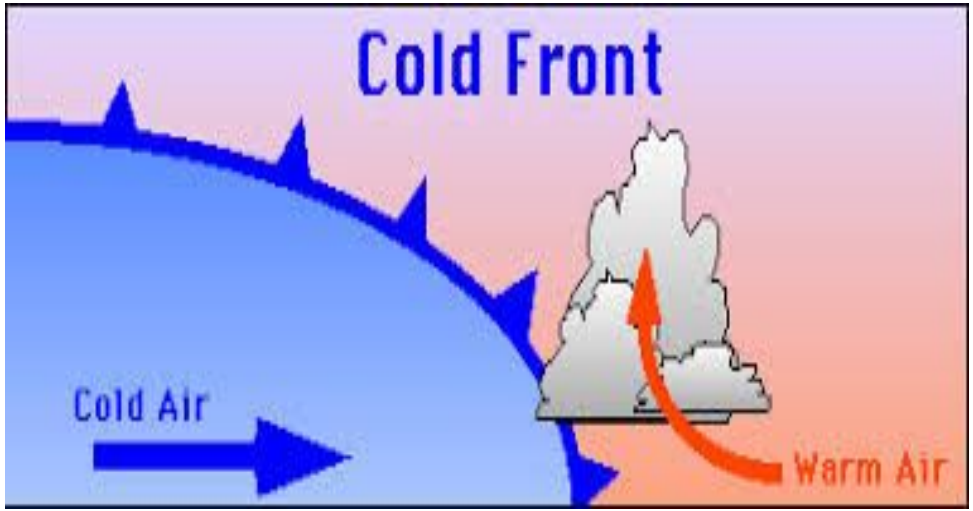

A Cold front is the leading edge of a mass of cold air.

Vocabulary - Warm front

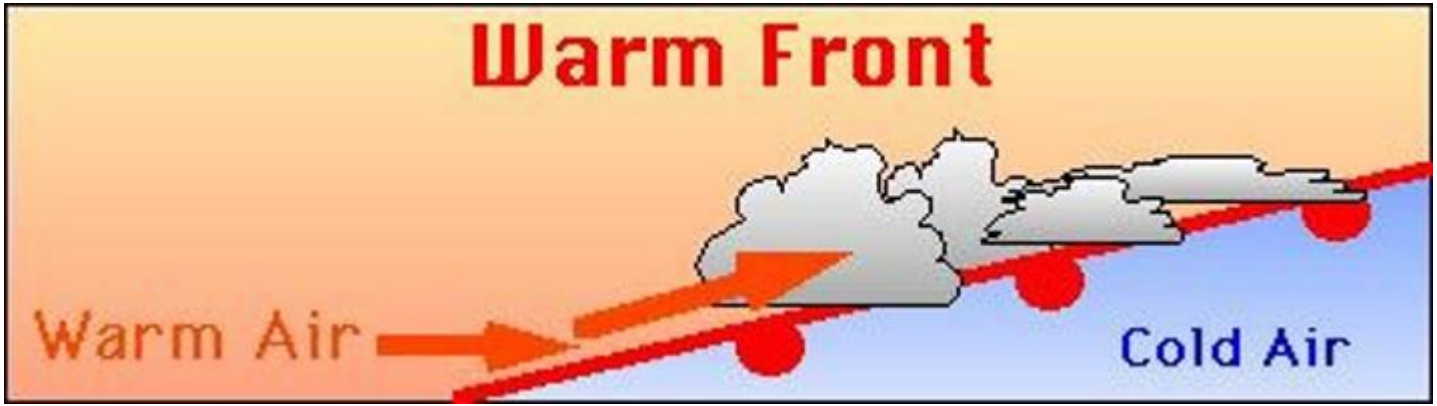

A Warm front is the leading edge of a mass of warm air.

Practice 3: Graphic Interpretation

The next slide will show you what a high-pressure system and a low-pressure system looks like. **On your paper**, write down <u>three</u> observations that you made when looking at the graphic.

High and Low Pressure...a Comparison

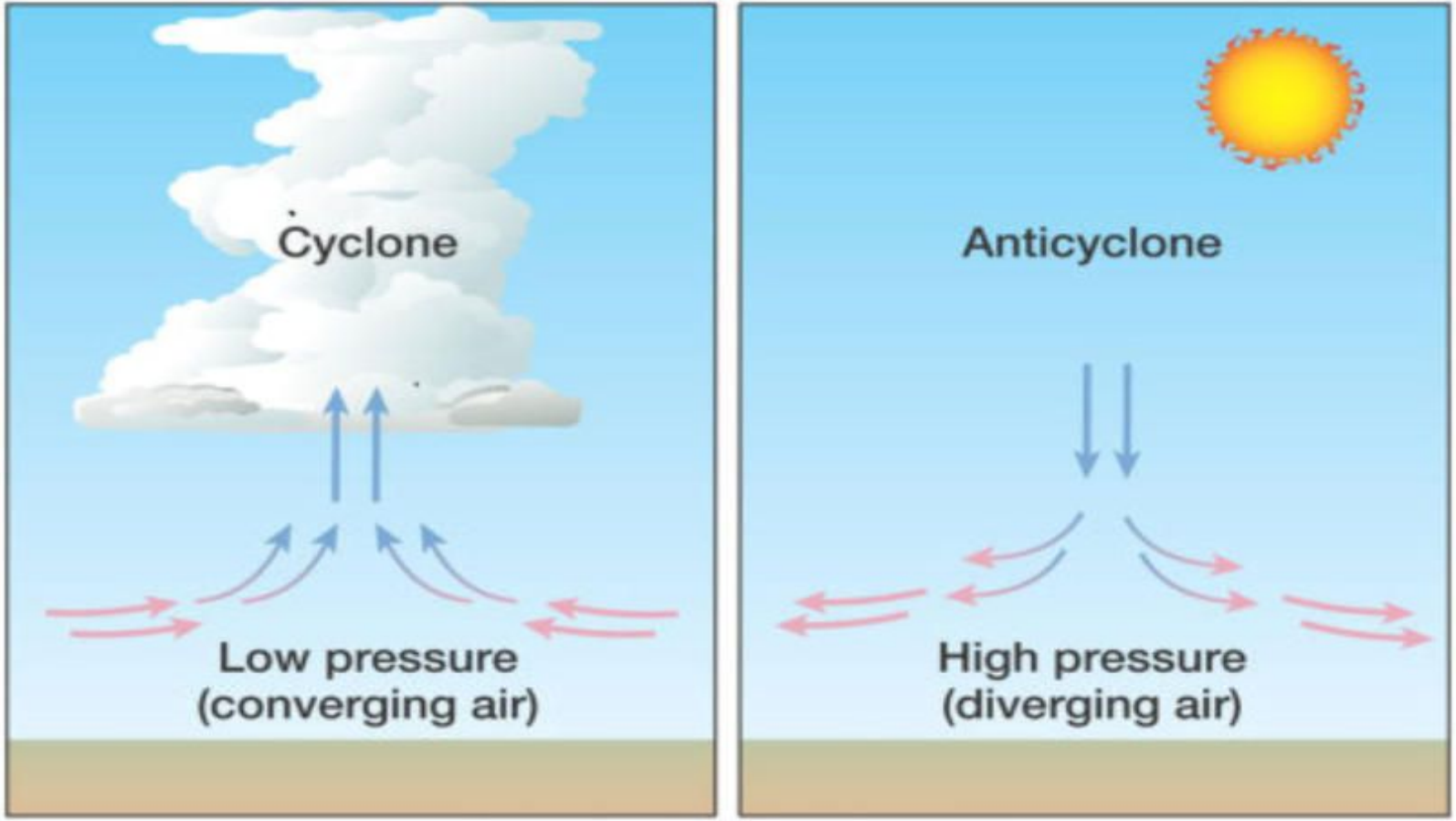

Copyright © 2005 Pearson Prentice Hall, Inc.

Graphic Answers! Cyclone

Here is a list of some observations that you might have made…

Cyclone: Low pressure (on left side)

- Arrows show air moving together (converging)
- Arros start as red (warm air) and change to blue (cooler air) as air rises into cloud.
- Large cloud.

*** A discussion of the term “cyclone” is on the next slide

Cyclone! What exactly does that mean?

FYI: If you saw the movie “The Wizard of Oz,” you may remember that the tornado was referred to as a “cyclone.” A cyclone in meteorology (weather) terms is a low-pressure column of air that spins counter-clockwise. What we call a hurricane is referred to as a “cyclone” which has formed in the Indian Ocean.

Graphic Answers: Anticyclone

- High pressure
- No clouds, sunny blue sky
- Air moves downward and is cold (blue arrows)
- Air warms as it moves towards Earth’s heated surface (red arrows)
- Diverging air! Moving apart...

Predicting: What will the weather be?

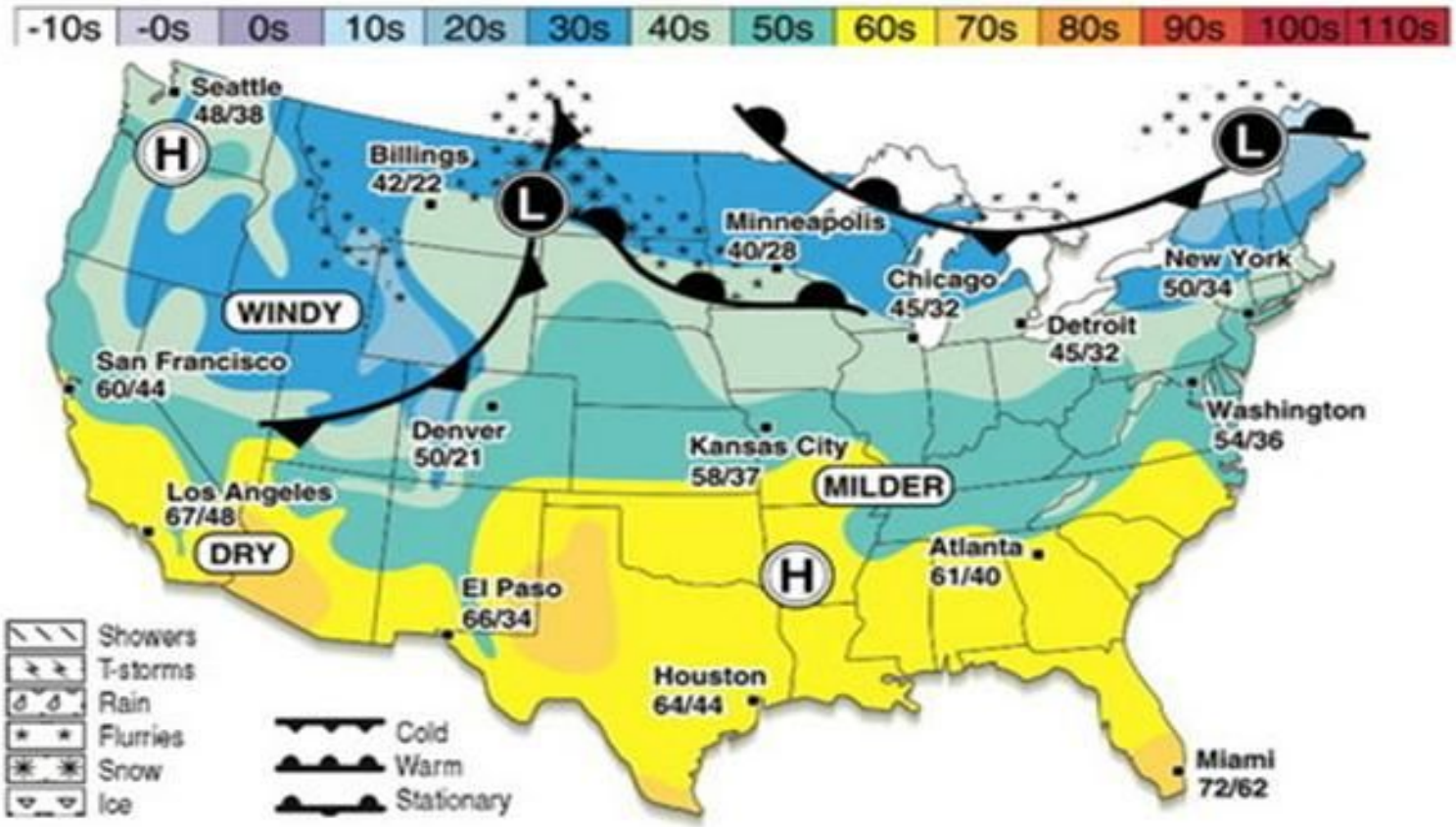

Let’s watch this short video about weather maps.

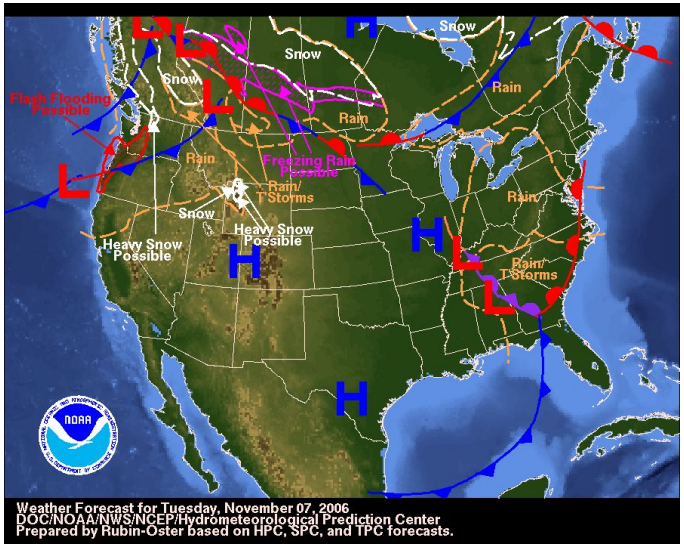

[How to Read a Weather Map]

Practice 4: Reading a Weather Map: Symbols

In order to understand a weather map, we need to go over the symbols. The map on the next slide will explain the symbols on the map. Draw and label the following symbols:

1) High-pressure centers
2) Low-pressure centers
3) Cold front
4) Warm front
5) Rain
6) Snow

Symbols on a Weather Map...

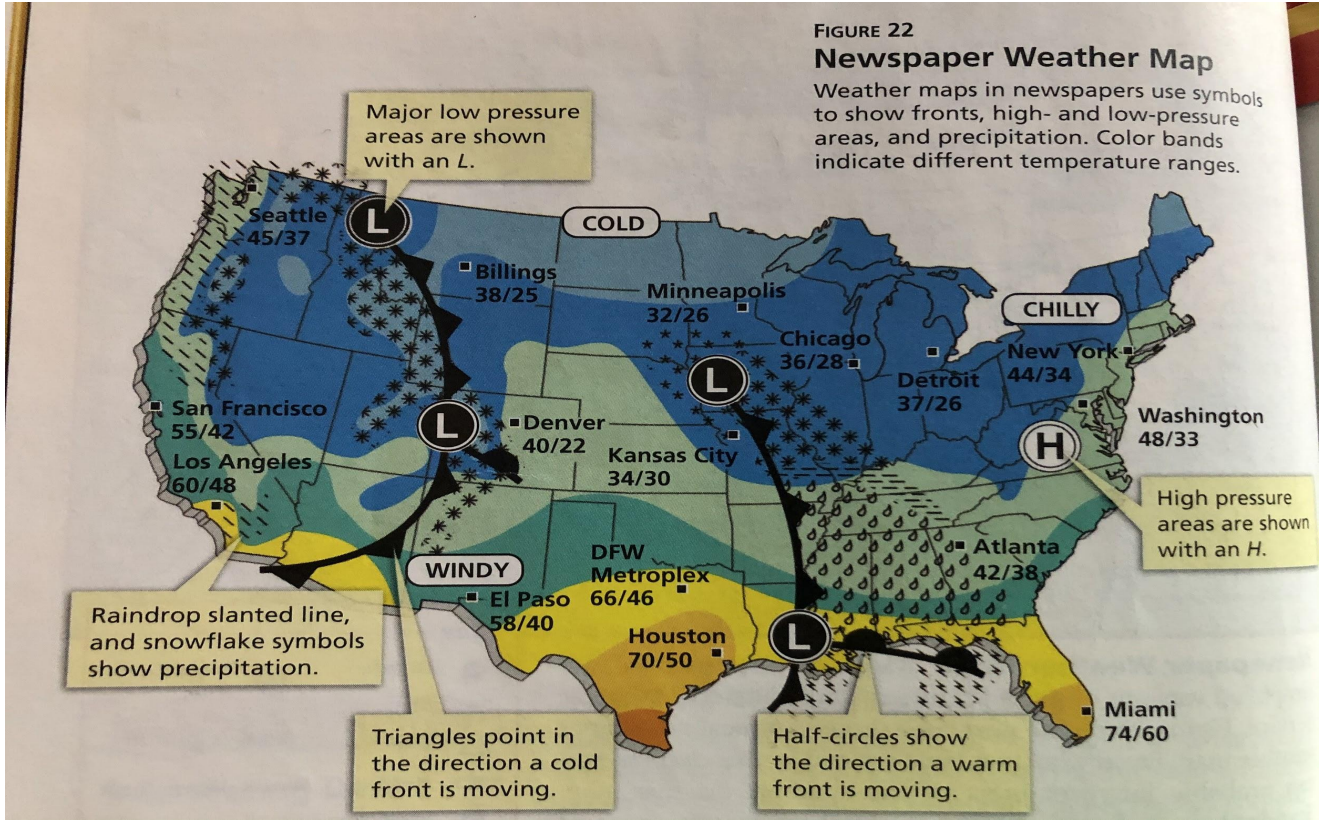

Practice 5: Reading a Weather Map - Skill Lab

Click on the link below to find the Weather Map Skills Lab:

Predicting: What will the weather be?

Quick Quiz! Write your answers on your sheet of paper.

1) What type of weather do high pressure systems usually bring?

2) What type of weather do low pressure systems usually bring?

3) Do pressure systems usually move east to west OR west to east across the United States?

Answer key: Check your answers!

1) High pressure: Clear and Sunny skies!

2) Low pressure: Rain, snow or storms

3) Pressure systems (and fronts) usually move west to east across the United States.